Math Test – No Calculator

25 MINUTES, 20 QUESTIONS

Turn to Section 3 of your answer sheet to answer the questions in this section.

DIRECTIONS

For questions 1-15, solve each problem, choose the best answer from the choices provided, and fill in the corresponding circle on your answer sheet. **For questions 16-20**, solve the problem and enter your answer in the grid on the answer sheet. Please refer to the directions before question 16 on how to enter your answers in the grid. You may use any available space in your test booklet for scratch work.

NOTES

1. The use of a calculator **is not permitted**.
2. All variables and expressions used represent real numbers unless otherwise indicated.
3. Figures provided in this test are drawn to scale unless otherwise indicated.
4. All figures lie in a plane unless otherwise indicated.
5. Unless otherwise indicated, the domain of a given function f is the set of all real numbers x for which $f(x)$ is a real number.

REFERENCE

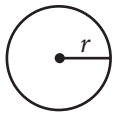

$A = \pi r^2$
$C = 2\pi r$

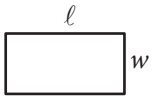

$A = \ell w$

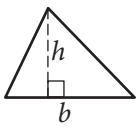

$A = \frac{1}{2}bh$

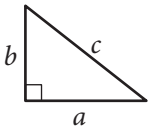

$c^2 = a^2 + b^2$

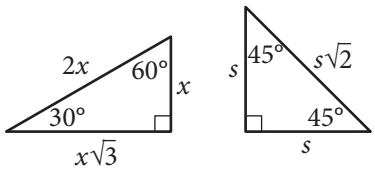

Special Right Triangles

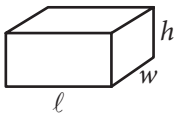

$V = \ell wh$

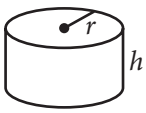

$V = \pi r^2 h$

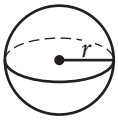

$V = \frac{4}{3}\pi r^3$

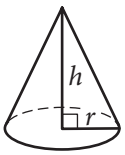

$V = \frac{1}{3}\pi r^2 h$

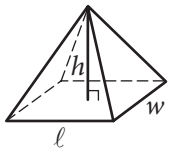

$V = \frac{1}{3}\ell wh$

The number of degrees of arc in a circle is 360.
The number of radians of arc in a circle is 2π.
The sum of the measures in degrees of the angles of a triangle is 180.

Unauthorized copying or reuse of any part of this page is illegal.

CONTINUE

1

$$3x + x + x + x - 3 - 2 = 7 + x + x$$

In the equation above, what is the value of x ?

A) $-\frac{5}{7}$

B) 1

C) $\frac{12}{7}$

D) 3

2

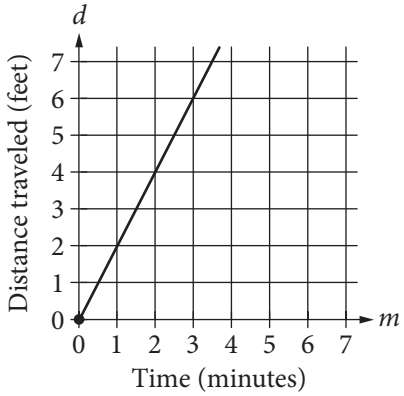

The graph above shows the distance traveled d, in feet, by a product on a conveyor belt m minutes after the product is placed on the belt. Which of the following equations correctly relates d and m ?

A) $d = 2m$

B) $d = \frac{1}{2}m$

C) $d = m + 2$

D) $d = 2m + 2$

Unauthorized copying or reuse of any part of this page is illegal.

CONTINUE

3

The formula below is often used by project managers to compute E, the estimated time to complete a job, where O is the shortest completion time, P is the longest completion time, and M is the most likely completion time.

$$E = \frac{O + 4M + P}{6}$$

Which of the following correctly gives P in terms of E, O, and M ?

A) $P = 6E - O - 4M$

B) $P = -6E + O + 4M$

C) $P = \frac{O + 4M + E}{6}$

D) $P = \frac{O + 4M - E}{6}$

4

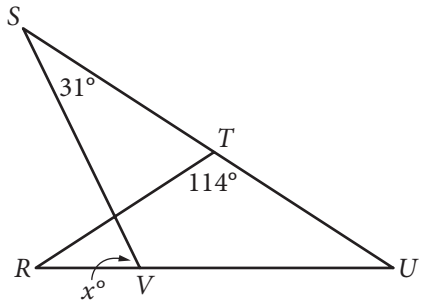

In the figure above, $RT = TU$. What is the value of x ?

A) 72

B) 66

C) 64

D) 58

5

The width of a rectangular dance floor is w feet. The length of the floor is 6 feet longer than its width. Which of the following expresses the perimeter, in feet, of the dance floor in terms of w ?

A) $2w + 6$

B) $4w + 12$

C) $w^2 + 6$

D) $w^2 + 6w$

6

$$y > 2x - 1$$
$$2x > 5$$

Which of the following consists of the y-coordinates of all the points that satisfy the system of inequalities above?

A) $y > 6$

B) $y > 4$

C) $y > \frac{5}{2}$

D) $y > \frac{3}{2}$

Unauthorized copying or reuse of any part of this page is illegal.

CONTINUE

7

$$\sqrt{2x+6}+4=x+3$$

What is the solution set of the equation above?

A) $\{-1\}$

B) $\{5\}$

C) $\{-1, 5\}$

D) $\{0, -1, 5\}$

8

$$f(x)=x^3-9x$$
$$g(x)=x^2-2x-3$$

Which of the following expressions is equivalent to $\frac{f(x)}{g(x)}$, for $x>3$?

A) $\frac{1}{x+1}$

B) $\frac{x+3}{x+1}$

C) $\frac{x(x-3)}{x+1}$

D) $\frac{x(x+3)}{x+1}$

9

$$(x-6)^2+(y+5)^2=16$$

In the xy-plane, the graph of the equation above is a circle. Point P is on the circle and has coordinates $(10, -5)$. If $\overline{PQ}$ is a diameter of the circle, what are the coordinates of point Q ?

A) $(2, -5)$

B) $(6, -1)$

C) $(6, -5)$

D) $(6, -9)$

10

A group of 202 people went on an overnight camping trip, taking 60 tents with them. Some of the tents held 2 people each, and the rest held 4 people each. Assuming all the tents were filled to capacity and every person got to sleep in a tent, exactly how many of the tents were 2-person tents?

A) 30

B) 20

C) 19

D) 18

Unauthorized copying or reuse of any part of this page is illegal.

CONTINUE

11

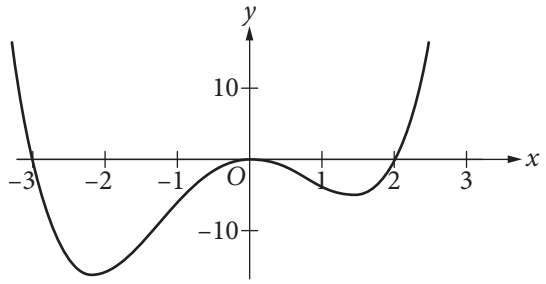

Which of the following could be the equation of the graph above?

A) $y = x(x-2)(x+3)$

B) $y = x^2(x-2)(x+3)$

C) $y = x(x+2)(x-3)$

D) $y = x^2(x+2)(x-3)$

12

If $\frac{2a}{b} = \frac{1}{2}$, what is the value of $\frac{b}{a}$?

A) $\frac{1}{8}$

B) $\frac{1}{4}$

C) 2

D) 4

13

Oil and gas production in a certain area dropped from 4 million barrels in 2000 to 1.9 million barrels in 2013. Assuming that the oil and gas production decreased at a constant rate, which of the following linear functions f best models the production, in millions of barrels, t years after the year 2000?

A) $f(t) = \frac{21}{130}t + 4$

B) $f(t) = \frac{19}{130}t + 4$

C) $f(t) = -\frac{21}{130}t + 4$

D) $f(t) = -\frac{19}{130}t + 4$

Unauthorized copying or reuse of any part of this page is illegal.

CONTINUE

14

$$y = x^2 + 3x - 7$$
$$y - 5x + 8 = 0$$

How many solutions are there to the system of equations above?

A) There are exactly 4 solutions.

B) There are exactly 2 solutions.

C) There is exactly 1 solution.

D) There are no solutions.

15

$$g(x) = 2x - 1$$
$$h(x) = 1 - g(x)$$

The functions g and h are defined above. What is the value of $h(0)$?

A) -2

B) 0

C) 1

D) 2

Unauthorized copying or reuse of any part of this page is illegal.

CONTINUE

DIRECTIONS

For questions 16-20, solve the problem and enter your answer in the grid, as described below, on the answer sheet.

1. Although not required, it is suggested that you write your answer in the boxes at the top of the columns to help you fill in the circles accurately. You will receive credit only if the circles are filled in correctly.
2. Mark no more than one circle in any column.
3. No question has a negative answer.
4. Some problems may have more than one correct answer. In such cases, grid only one answer.
5. **Mixed numbers** such as $3\frac{1}{2}$ must be gridded as 3.5 or 7/2. (If 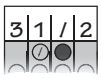 is entered into the grid, it will be interpreted as $\frac{31}{2}$, not $3\frac{1}{2}$.)
6. **Decimal answers:** If you obtain a decimal answer with more digits than the grid can accommodate, it may be either rounded or truncated, but it must fill the entire grid.

Answer: $\frac{7}{12}$

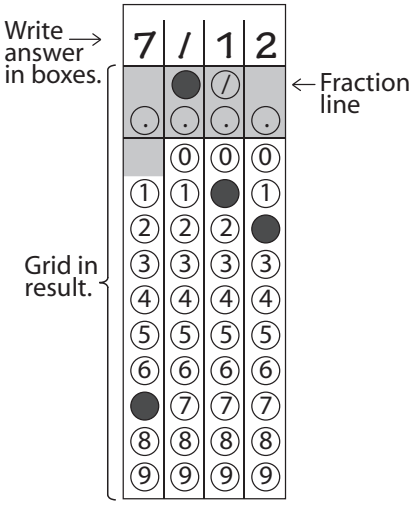

Answer: 2.5

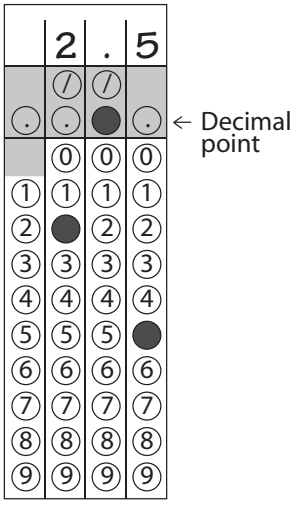

Acceptable ways to grid $\frac{2}{3}$ are:

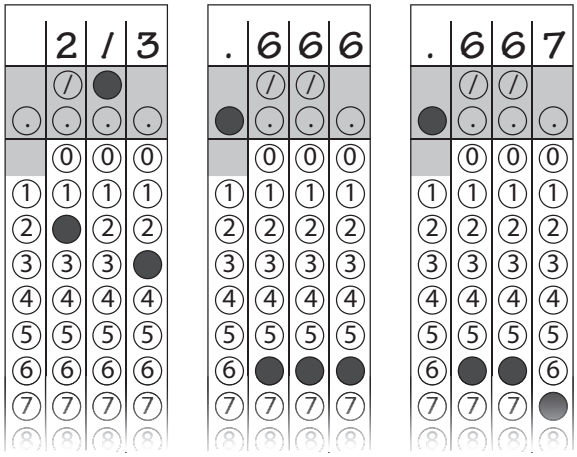

Answer: 201 – either position is correct

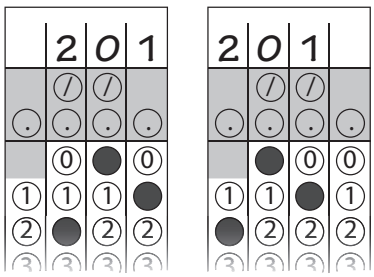

NOTE: You may start your answers in any column, space permitting. Columns you don't need to use should be left blank.

Unauthorized copying or reuse of any part of this page is illegal.

CONTINUE

16

$$x^2 + x - 12 = 0$$

If a is a solution of the equation above and $a > 0$, what is the value of a ?

17

The sum of $-2x^2 + x + 31$ and $3x^2 + 7x - 8$ can be written in the form $ax^2 + bx + c$, where a, b, and c are constants. What is the value of $a + b + c$?

18

$$-x + y = -3.5$$
$$x + 3y = 9.5$$

If (x, y) satisfies the system of equations above, what is the value of y ?

19

A start-up company opened with 8 employees. The company's growth plan assumes that 2 new employees will be hired each quarter (every 3 months) for the first 5 years. If an equation is written in the form $y = ax + b$ to represent the number of employees, y, employed by the company x quarters after the company opened, what is the value of b ?

20

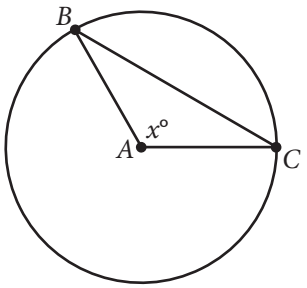

Note: Figure not drawn to scale.

In the circle above, point A is the center and the length of arc $\widehat{BC}$ is $\frac{2}{5}$ of the circumference of the circle. What is the value of x ?

STOP

If you finish before time is called, you may check your work on this section only. Do not turn to any other section.

Unauthorized copying or reuse of any part of this page is illegal.