# Math Test – Calculator

## 55 MINUTES, 38 QUESTIONS

**Turn to Section 4 of your answer sheet to answer the questions in this section.**

**DIRECTIONS**

**For questions 1-30**, solve each problem, choose the best answer from the choices provided, and fill in the corresponding circle on your answer sheet. **For questions 31-38**, solve the problem and enter your answer in the grid on the answer sheet. Please refer to the directions before question 31 on how to enter your answers in the grid. You may use any available space in your test booklet for scratch work.

**NOTES**

1. The use of a calculator **is permitted**.
2. All variables and expressions used represent real numbers unless otherwise indicated.
3. Figures provided in this test are drawn to scale unless otherwise indicated.
4. All figures lie in a plane unless otherwise indicated.
5. Unless otherwise indicated, the domain of a given function $f$ is the set of all real numbers $x$ for which $f(x)$ is a real number.

**REFERENCE**

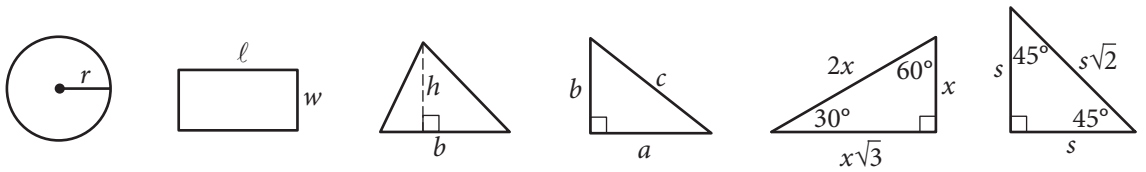


$A = \pi r^2$
$C = 2\pi r$

$A = \ell w$

$A = \frac{1}{2}bh$

$c^2 = a^2 + b^2$

Special Right Triangles

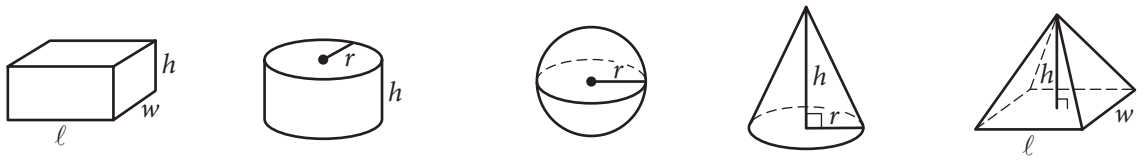


$V = \ell wh$

$V = \pi r^2 h$

$V = \frac{4}{3}\pi r^3$

$V = \frac{1}{3}\pi r^2 h$

$V = \frac{1}{3}\ell wh$

The number of degrees of arc in a circle is 360.
The number of radians of arc in a circle is $2\pi$.
The sum of the measures in degrees of the angles of a triangle is 180.

Unauthorized copying or reuse of any part of this page is illegal.



CONTINUE

**1**

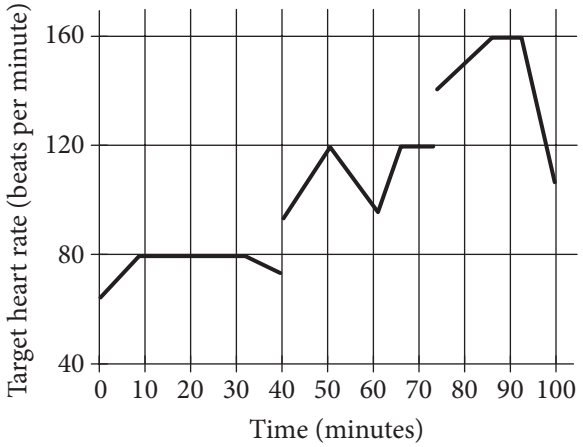

John runs at different speeds as part of his training program. The graph shows his target heart rate at different times during his workout. On which interval is the target heart rate strictly increasing then strictly decreasing?

A) Between 0 and 30 minutes

B) Between 40 and 60 minutes

C) Between 50 and 65 minutes

D) Between 70 and 90 minutes

**2**

If $y = kx$, where $k$ is a constant, and $y = 24$ when $x = 6$, what is the value of $y$ when $x = 5$ ?

A) 6

B) 15

C) 20

D) 23

**3**

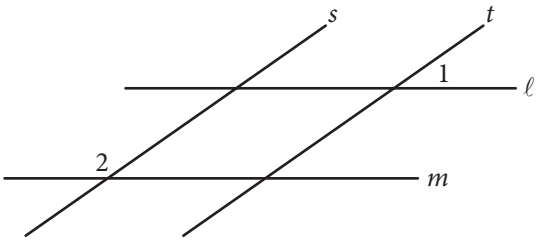


In the figure above, lines $\ell$ and $m$ are parallel and lines $s$ and $t$ are parallel. If the measure of $\angle 1$ is 35°, what is the measure of $\angle 2$ ?

A) 35°

B) 55°

C) 70°

D) 145°

**4**

If $16 + 4x$ is 10 more than 14, what is the value of $8x$ ?

A) 2

B) 6

C) 16

D) 80

Unauthorized copying or reuse of any part of this page is illegal.



CONTINUE

5

Which of the following graphs best shows a strong negative association between $d$ and $t$ ?

A)
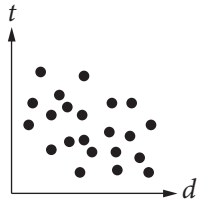


B)
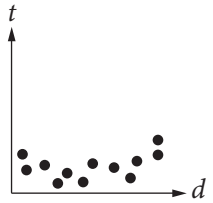


C)
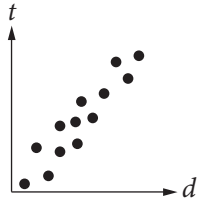


D)
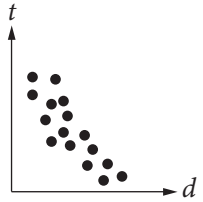


6

| |
|---|
| 1 decagram = 10 grams |
| 1,000 milligrams = 1 gram |

A hospital stores one type of medicine in 2-decagram containers. Based on the information given in the box above, how many 1-milligram doses are there in one 2-decagram container?

A) 0.002

B) 200

C) 2,000

D) 20,000

Unauthorized copying or reuse of any part of this page is illegal.



CONTINUE

7

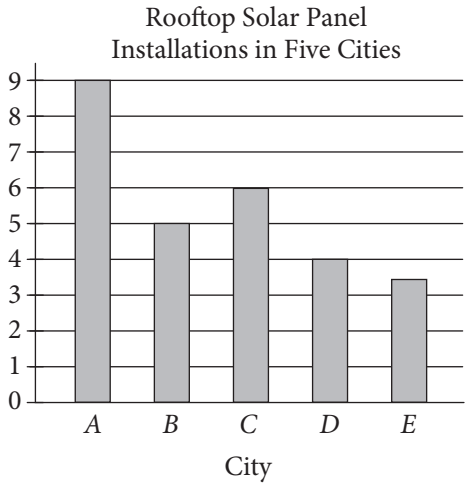


The number of rooftops with solar panel installations in 5 cities is shown in the graph above. If the total number of installations is 27,500, what is an appropriate label for the vertical axis of the graph?

A) Number of installations (in tens)

B) Number of installations (in hundreds)

C) Number of installations (in thousands)

D) Number of installations (in tens of thousands)

8

For what value of $n$ is $|n - 1| + 1$ equal to 0 ?

A) 0

B) 1

C) 2

D) There is no such value of $n$.

Unauthorized copying or reuse of any part of this page is illegal.



CONTINUE

**Questions 9 and 10 refer to the following information.**

$$a = 1{,}052 + 1.08t$$

The speed of a sound wave in air depends on the air temperature. The formula above shows the relationship between $a$, the speed of a sound wave, in feet per second, and $t$, the air temperature, in degrees Fahrenheit (°F).

**9**

Which of the following expresses the air temperature in terms of the speed of a sound wave?

A) $t = \dfrac{a - 1{,}052}{1.08}$

B) $t = \dfrac{a + 1{,}052}{1.08}$

C) $t = \dfrac{1{,}052 - a}{1.08}$

D) $t = \dfrac{1.08}{a + 1{,}052}$

**10**

At which of the following air temperatures will the speed of a sound wave be closest to 1,000 feet per second?

A) −46°F

B) −48°F

C) −49°F

D) −50°F

**11**

Which of the following numbers is NOT a solution of the inequality $3x - 5 \geq 4x - 3$ ?

A) −1

B) −2

C) −3

D) −5

**12**

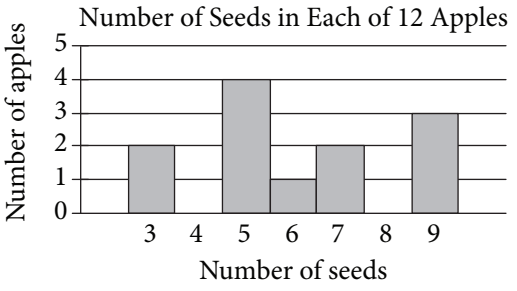


Based on the histogram above, of the following, which is closest to the average (arithmetic mean) number of seeds per apple?

A) 4

B) 5

C) 6

D) 7

Unauthorized copying or reuse of any part of this page is illegal.



CONTINUE

13

| | | Course | | | |
|---|---|---|---|---|---|
| | | Algebra I | Geometry | Algebra II | Total |
| Gender | Female | 35 | 53 | 62 | 150 |
| | Male | 44 | 59 | 57 | 160 |
| | Total | 79 | 112 | 119 | 310 |

A group of tenth-grade students responded to a survey that asked which math course they were currently enrolled in. The survey data were broken down as shown in the table above. Which of the following categories accounts for approximately 19 percent of all the survey respondents?

A) Females taking Geometry

B) Females taking Algebra II

C) Males taking Geometry

D) Males taking Algebra I

14

| Lengths of Fish (in inches) | | | | | | |
|---|---|---|---|---|---|---|
| 8 | 9 | 9 | 9 | 10 | 10 | 11 |
| 11 | 12 | 12 | 12 | 12 | 13 | 13 |
| 13 | 14 | 14 | 15 | 15 | 16 | 24 |

The table above lists the lengths, to the nearest inch, of a random sample of 21 brown bullhead fish. The outlier measurement of 24 inches is an error. Of the mean, median, and range of the values listed, which will change the most if the 24-inch measurement is removed from the data?

A) Mean

B) Median

C) Range

D) They will all change by the same amount.

Unauthorized copying or reuse of any part of this page is illegal.



CONTINUE

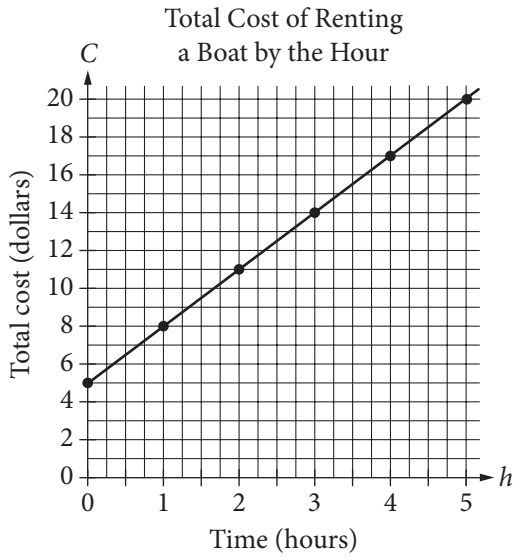

**Questions 15 and 16 refer to the following information.**

The graph above displays the total cost $C$, in dollars, of renting a boat for $h$ hours.

**15**

What does the $C$-intercept represent in the graph?

A) The initial cost of renting the boat

B) The total number of boats rented

C) The total number of hours the boat is rented

D) The increase in cost to rent the boat for each additional hour

**16**

Which of the following represents the relationship between $h$ and $C$ ?

A) $C = 5h$

B) $C = \frac{3}{4}h + 5$

C) $C = 3h + 5$

D) $h = 3C$

**17**

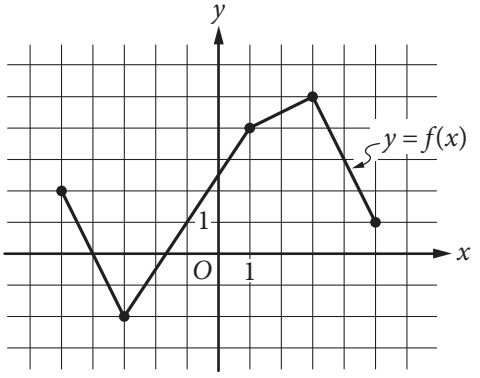


The complete graph of the function $f$ is shown in the $xy$-plane above. For what value of $x$ is the value of $f(x)$ at its minimum?

A) $-5$

B) $-3$

C) $-2$

D) $3$

Unauthorized copying or reuse of any part of this page is illegal.



CONTINUE

18

$$y < -x + a$$
$$y > x + b$$

In the $xy$-plane, if $(0, 0)$ is a solution to the system of inequalities above, which of the following relationships between $a$ and $b$ must be true?

A) $a > b$

B) $b > a$

C) $|a| > |b|$

D) $a = -b$

19

A food truck sells salads for \$6.50 each and drinks for \$2.00 each. The food truck's revenue from selling a total of 209 salads and drinks in one day was \$836.50. How many salads were sold that day?

A) 77

B) 93

C) 99

D) 105

Unauthorized copying or reuse of any part of this page is illegal.



CONTINUE

20

Alma bought a laptop computer at a store that gave a 20 percent discount off its original price. The total amount she paid to the cashier was $p$ dollars, including an 8 percent sales tax on the discounted price. Which of the following represents the original price of the computer in terms of $p$ ?

A) $0.88p$

B) $\frac{p}{0.88}$

C) $(0.8)(1.08)p$

D) $\frac{p}{(0.8)(1.08)}$

21

Dreams Recalled during One Week

| | None | 1 to 4 | 5 or more | Total |
|---|---|---|---|---|
| Group X | 15 | 28 | 57 | 100 |
| Group Y | 21 | 11 | 68 | 100 |
| Total | 36 | 39 | 125 | 200 |

The data in the table above were produced by a sleep researcher studying the number of dreams people recall when asked to record their dreams for one week. Group X consisted of 100 people who observed early bedtimes, and Group Y consisted of 100 people who observed later bedtimes. If a person is chosen at random from those who recalled at least 1 dream, what is the probability that the person belonged to Group Y ?

A) $\frac{68}{100}$

B) $\frac{79}{100}$

C) $\frac{79}{164}$

D) $\frac{164}{200}$

Unauthorized copying or reuse of any part of this page is illegal.



CONTINUE

**Questions 22 and 23 refer to the following information.**

Annual Budgets for Different Programs in Kansas, 2007 to 2010

| Program | Year | | | |
|---|---|---|---|---|
| | 2007 | 2008 | 2009 | 2010 |
| Agriculture/natural resources | 373,904 | 358,708 | 485,807 | 488,106 |
| Education | 2,164,607 | 2,413,984 | 2,274,514 | 3,008,036 |
| General government | 14,347,325 | 12,554,845 | 10,392,107 | 14,716,155 |
| Highways and transportation | 1,468,482 | 1,665,636 | 1,539,480 | 1,773,893 |
| Human resources | 4,051,050 | 4,099,067 | 4,618,444 | 5,921,379 |
| Public safety | 263,463 | 398,326 | 355,935 | 464,233 |

The table above lists the annual budget, in thousands of dollars, for each of six different state programs in Kansas from 2007 to 2010.

**22**

Which of the following best approximates the average rate of change in the annual budget for agriculture/natural resources in Kansas from 2008 to 2010 ?

A) $50,000,000 per year
B) $65,000,000 per year
C) $75,000,000 per year
D) $130,000,000 per year

**23**

Of the following, which program's ratio of its 2007 budget to its 2010 budget is closest to the human resources program's ratio of its 2007 budget to its 2010 budget?

A) Agriculture/natural resources
B) Education
C) Highways and transportation
D) Public safety

Unauthorized copying or reuse of any part of this page is illegal.



CONTINUE

24

Which of the following is an equation of a circle in the $xy$-plane with center $(0, 4)$ and a radius with endpoint $\left(\frac{4}{3}, 5\right)$ ?

A) $x^2 + (y - 4)^2 = \frac{25}{9}$

B) $x^2 + (y + 4)^2 = \frac{25}{9}$

C) $x^2 + (y - 4)^2 = \frac{5}{3}$

D) $x^2 + (y + 4)^2 = \frac{3}{5}$

25

$$h = -4.9t^2 + 25t$$

The equation above expresses the approximate height $h$, in meters, of a ball $t$ seconds after it is launched vertically upward from the ground with an initial velocity of 25 meters per second. After approximately how many seconds will the ball hit the ground?

A) 3.5

B) 4.0

C) 4.5

D) 5.0

26

Katarina is a botanist studying the production of pears by two types of pear trees. She noticed that Type A trees produced 20 percent more pears than Type B trees did. Based on Katarina's observation, if the Type A trees produced 144 pears, how many pears did the Type B trees produce?

A) 115

B) 120

C) 124

D) 173

27

A square field measures 10 meters by 10 meters. Ten students each mark off a randomly selected region of the field; each region is square and has side lengths of 1 meter, and no two regions overlap. The students count the earthworms contained in the soil to a depth of 5 centimeters beneath the ground's surface in each region. The results are shown in the table below.

| Region | Number of earthworms | Region | Number of earthworms |
|---|---|---|---|
| A | 107 | F | 141 |
| B | 147 | G | 150 |
| C | 146 | H | 154 |
| D | 135 | I | 176 |
| E | 149 | J | 166 |

Which of the following is a reasonable approximation of the number of earthworms to a depth of 5 centimeters beneath the ground's surface in the entire field?

A) 150

B) 1,500

C) 15,000

D) 150,000

Unauthorized copying or reuse of any part of this page is illegal.



CONTINUE

**28**

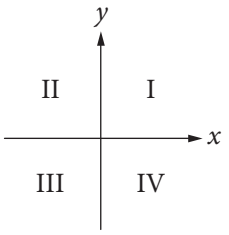


If the system of inequalities $y \geq 2x + 1$ and $y > \frac{1}{2}x - 1$ is graphed in the $xy$-plane above, which quadrant contains no solutions to the system?

A) Quadrant II
B) Quadrant III
C) Quadrant IV
D) There are solutions in all four quadrants.

**29**

For a polynomial $p(x)$, the value of $p(3)$ is $-2$. Which of the following must be true about $p(x)$ ?

A) $x - 5$ is a factor of $p(x)$.
B) $x - 2$ is a factor of $p(x)$.
C) $x + 2$ is a factor of $p(x)$.
D) The remainder when $p(x)$ is divided by $x - 3$ is $-2$.

**30**

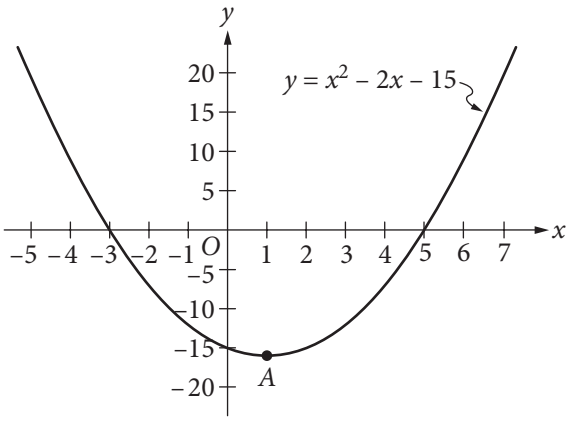


Which of the following is an equivalent form of the equation of the graph shown in the $xy$-plane above, from which the coordinates of vertex $A$ can be identified as constants in the equation?

A) $y = (x + 3)(x - 5)$
B) $y = (x - 3)(x + 5)$
C) $y = x(x - 2) - 15$
D) $y = (x - 1)^2 - 16$

Unauthorized copying or reuse of any part of this page is illegal.



CONTINUE

**DIRECTIONS**

**For questions 31–38,** solve the problem and enter your answer in the grid, as described below, on the answer sheet.

1. Although not required, it is suggested that you write your answer in the boxes at the top of the columns to help you fill in the circles accurately. You will receive credit only if the circles are filled in correctly.
2. Mark no more than one circle in any column.
3. No question has a negative answer.
4. Some problems may have more than one correct answer. In such cases, grid only one answer.
5. **Mixed numbers** such as $3\frac{1}{2}$ must be gridded as 3.5 or 7/2. (If 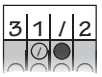 is entered into the grid, it will be interpreted as $\frac{31}{2}$, not $3\frac{1}{2}$.)
6. **Decimal answers:** If you obtain a decimal answer with more digits than the grid can accommodate, it may be either rounded or truncated, but it must fill the entire grid.

Answer: $\frac{7}{12}$

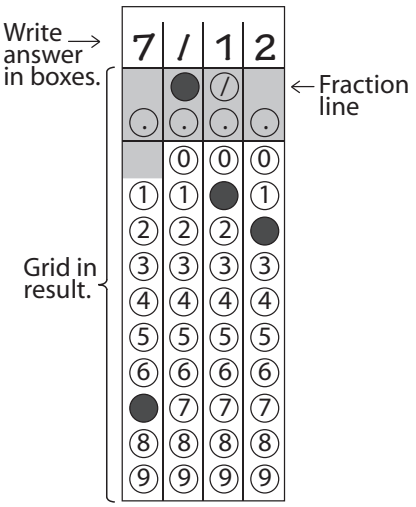


Answer: 2.5

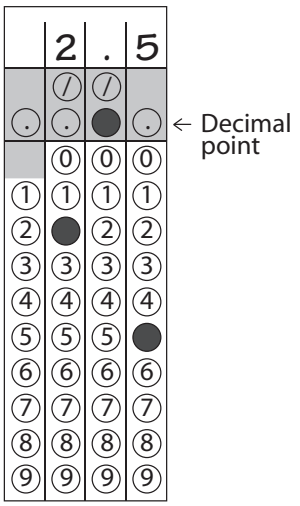


Acceptable ways to grid $\frac{2}{3}$ are:

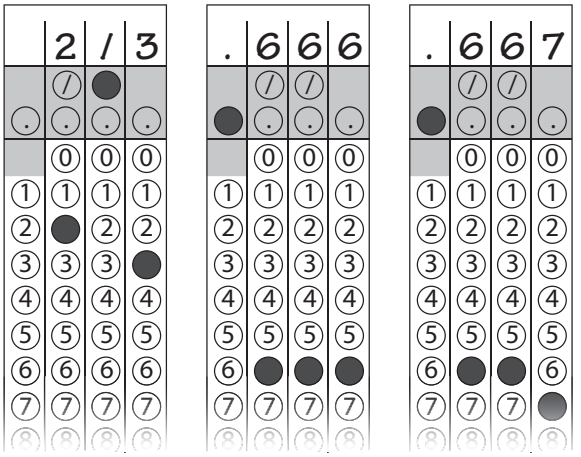


Answer: 201 – either position is correct

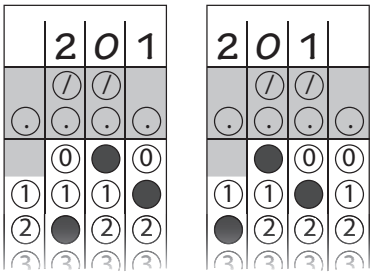


**NOTE:** You may start your answers in any column, space permitting. Columns you don't need to use should be left blank.

Unauthorized copying or reuse of any part of this page is illegal.



CONTINUE

**31**

Wyatt can husk at least 12 dozen ears of corn per hour and at most 18 dozen ears of corn per hour. Based on this information, what is a possible amount of time, in hours, that it could take Wyatt to husk 72 dozen ears of corn?

**32**

The posted weight limit for a covered wooden bridge in Pennsylvania is 6000 pounds. A delivery truck that is carrying $x$ identical boxes each weighing 14 pounds will pass over the bridge. If the combined weight of the empty delivery truck and its driver is 4500 pounds, what is the maximum possible value for $x$ that will keep the combined weight of the truck, driver, and boxes below the bridge's posted weight limit?

**33**

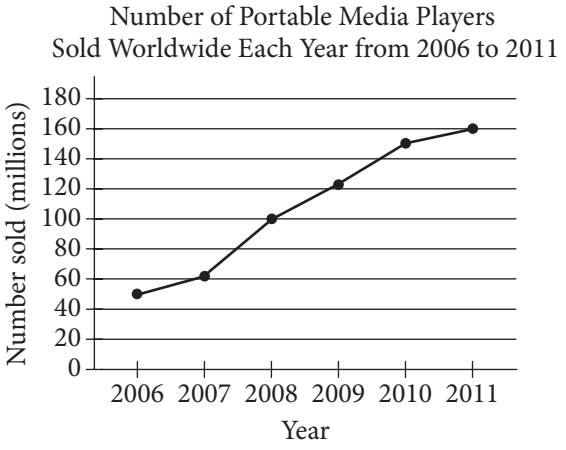


According to the line graph above, the number of portable media players sold in 2008 is what fraction of the number sold in 2011 ?

**34**

A local television station sells time slots for programs in 30-minute intervals. If the station operates 24 hours per day, every day of the week, what is the total number of 30-minute time slots the station can sell for Tuesday and Wednesday?

Unauthorized copying or reuse of any part of this page is illegal.



CONTINUE

35

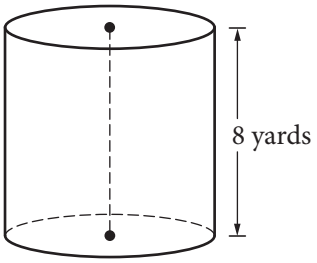


A dairy farmer uses a storage silo that is in the shape of the right circular cylinder above. If the volume of the silo is $72\pi$ cubic yards, what is the diameter of the base of the cylinder, in yards?

36

$$h(x) = \frac{1}{(x-5)^2 + 4(x-5) + 4}$$

For what value of $x$ is the function $h$ above undefined?

**Questions 37 and 38 refer to the following information.**

Jessica opened a bank account that earns 2 percent interest compounded annually. Her initial deposit was \$100, and she uses the expression $\$100(x)^t$ to find the value of the account after $t$ years.

37

What is the value of $x$ in the expression?

38

Jessica's friend Tyshaun found an account that earns 2.5 percent interest compounded annually. Tyshaun made an initial deposit of \$100 into this account at the same time Jessica made a deposit of \$100 into her account. After 10 years, how much more money will Tyshaun's initial deposit have earned than Jessica's initial deposit? (Round your answer to the nearest cent and ignore the dollar sign when gridding your response.)

# STOP

**If you finish before time is called, you may check your work on this section only. Do not turn to any other section.**

Unauthorized copying or reuse of any part of this page is illegal.